Xác định diện tích của phần các khối vuông có màu Họ và Tên:

Tìm diện tích của các hình có màu. Mỗi khối vuông là 1 centimet vuông (cm^2).

1)

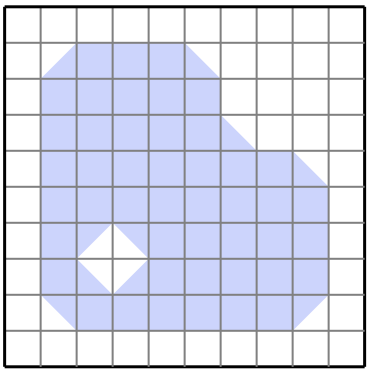

2)

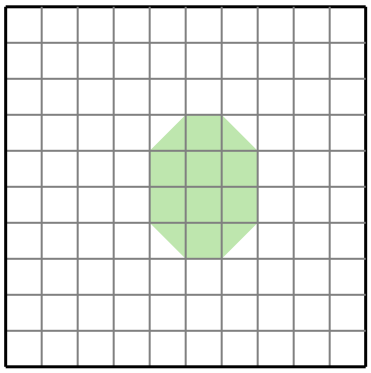

3)

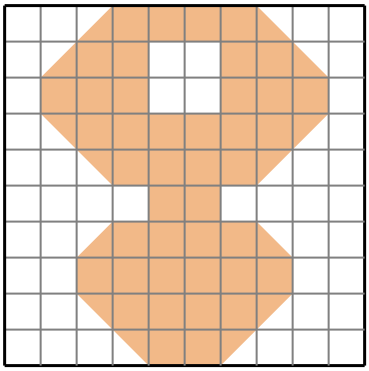

4)

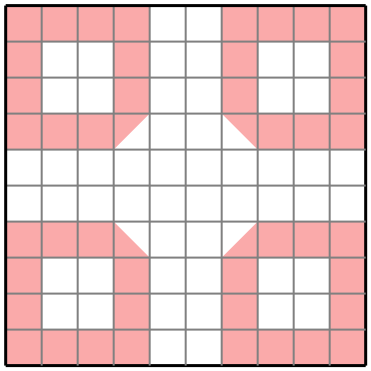

5)

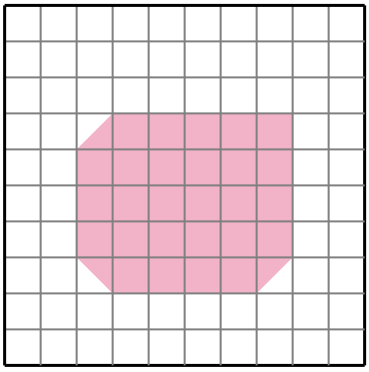

6)

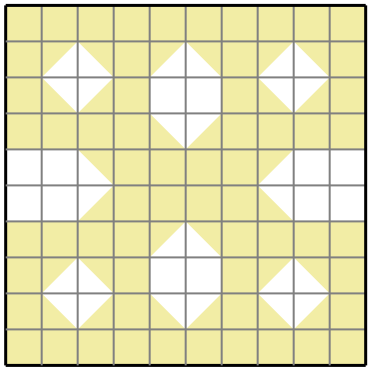

7)

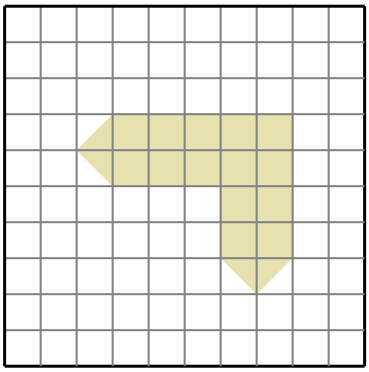

8)

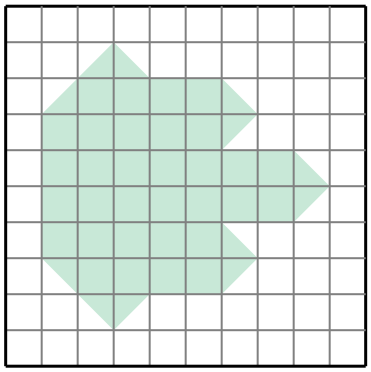

Câu trả lời

1. _____
2. _____
3. _____
4. _____
5. _____
6. _____
7. _____
8. _____

1-8	88	75	63	50	38	25	13	0

Xác định diện tích của phần các khối vuông có màu Họ và Tên: **Lời giải**

Tìm diện tích của các hình có màu. Mỗi khối vuông là 1 centimet vuông (cm^2).

1)

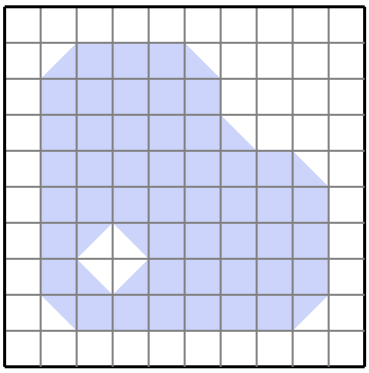

0
4
5
5,5
7,5
8
7
7
7
0

2)

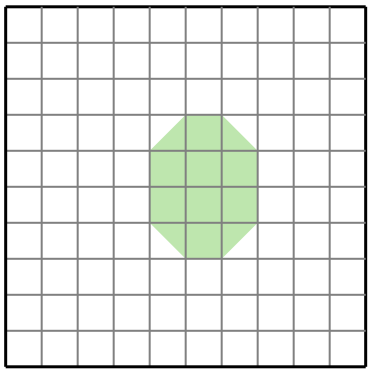

0
0
0
2
3
3
2
0
0
0

3)

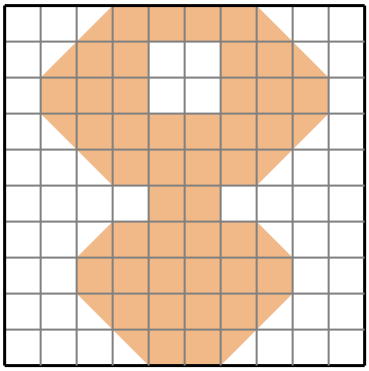

5
5
6
7
5
2
5
6
5
3

4)

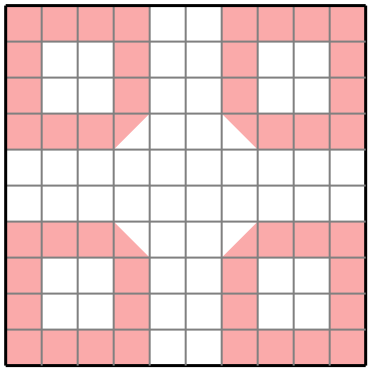

8
4
4
7
0
0
7
4
4
8

5)

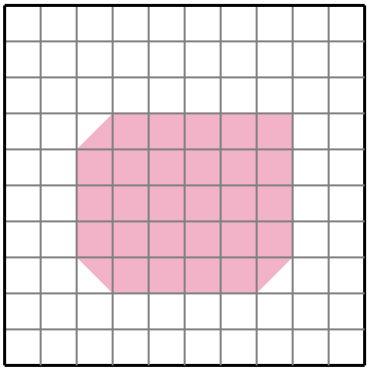

0
0
0
5,5
6
6
6
5
0
0

6)

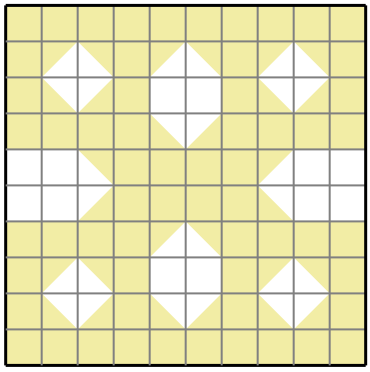

10
7
6
9
5
5
9
6
7
10

7)

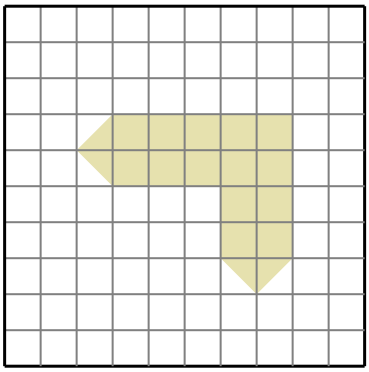

0
0
0
5,5
5,5
2
2
1
0
0

8)

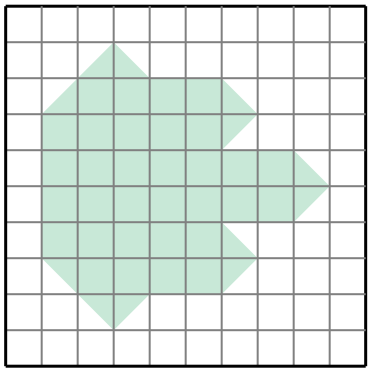

0
1
5
5,5
7,5
7,5
5,5
5
1
0

Câu trả lời

1. **51 u^2**
2. **10 u^2**
3. **49 u^2**
4. **46 u^2**
5. **28,5 u^2**
6. **74 u^2**
7. **16 u^2**
8. **38 u^2**

1-8	88	75	63	50	38	25	13	0